1. Draw one example of each of the following types of monosaccharides (there may be several correct answers) and indicate the number of possible stereoisomers while keeping the same D/L configuration.

(a)

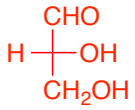

D-Aldotriose

1 possible

(b)

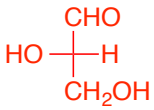

L-Aldotriose

1 possible

(c)

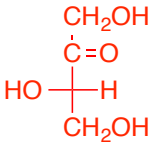

L-Ketotetrose

1 possible

(d)

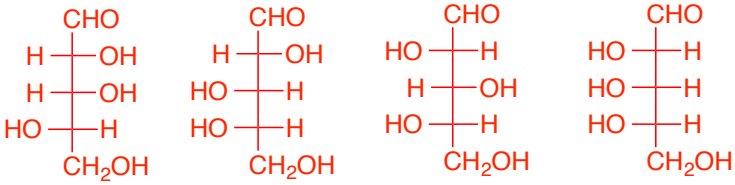

L-Aldopentose

4 possible

(e)

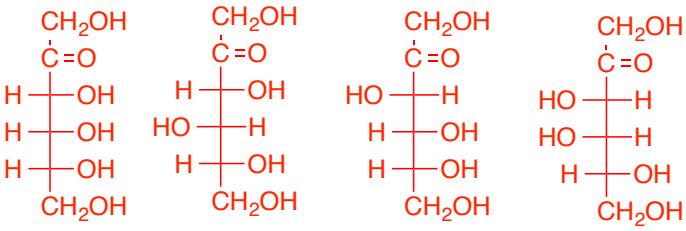

D-Ketohexose

4 possible

ANY ONE EXAMPLE IS CORRECT FOR (d), (e), & (f).
I WOULDN'T EXPECT YOU TO DRAW ALL STEREOISOMERS ON AN EXAM!

(f)

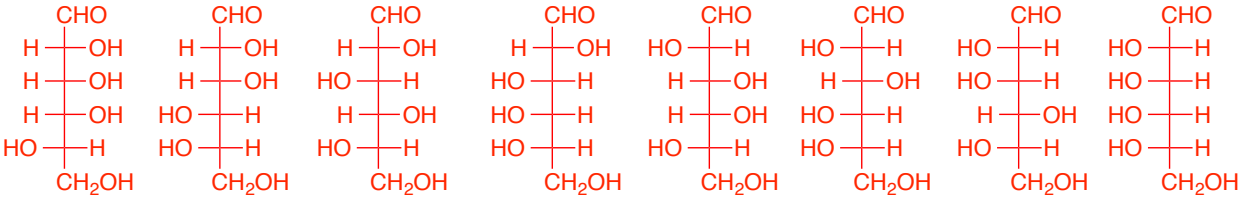

L-Aldohexose

8 possible

2. What is the relationship between the following monosaccarides (enantiomers, diastereomers, or epimers)? You'll find the structures of D-monosaccharides in chapter 25. You should be able to figure out the structures of the corresponding L-monosaccharides if you're paying attention to the reading! The only monosaccharide you're expected to memorize for exams is D-glucose.

a. D-glucose and L-glucose ARE ENANTIOMERS
b. D-glucose and D-allose ARE C3 EPIMERS (more specific than diastereomers)
c. D-allose and D-altrose ARE C2 EPIMERS (more specific than diastereomers)
d. D-altrose and D-glucose ARE DIASTEREOMERS (more than one chiral center is different)
e. D-glucose and D-mannose ARE C2 EPIMERS (more specific than diastereomers)
f. L-glucose and D-idose ARE C5 EPIMERS (more specific than diastereomers)

3.

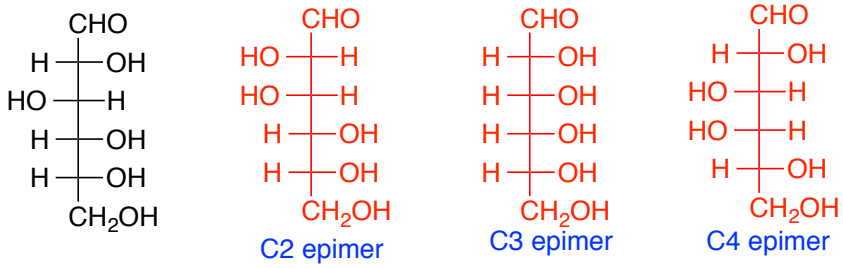

Fischer projections of D-glucose's epimers

D-Glucose

4.

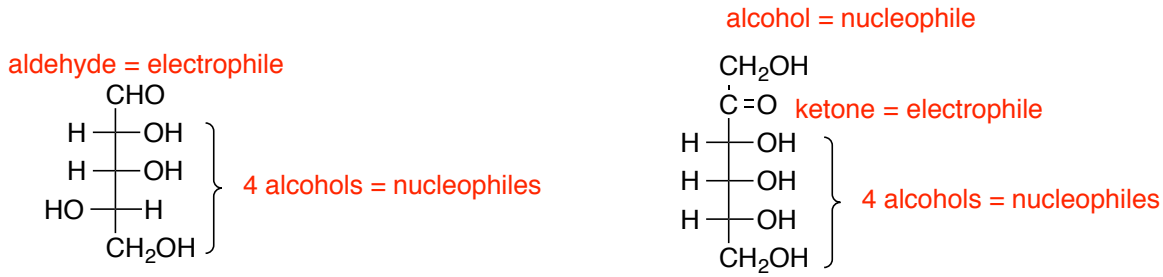

Monosaccharides can act as nucleophiles and/or electrophiles. Redraw any sugar from #1d and #1e and indicate the functional groups that could act as nucleophiles and those that can serve as electrophiles.

5.

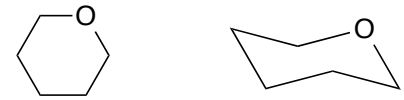

Redraw the following structures *exactly*. These are the backbone structures to be used for #6 of this worksheet. Pay special attention to the placement of the oxygen and the particular chair conformation used (no ring flips necessary!).

Haworth projection **Chair conformation** (NO KEY SHOULD BE NECESSARY!)

6. Draw Haworth projections and the chair conformation for the following aldohexoses using the backbone structures from #5. Consult Fig 25.3 of McMurry; memorize the structure of D-Glucose for the final exam.

Left or right side on Fischer projection

If it were LEFT UP to me, I'd be DOWN RIGHT angry * works for C2 through C4 *

Pointing up or down on the ring (Haworth or chair)

(a)

Haworth **Chair**

The C5 CH_2OH (penultimate) group always points "up" for D-sugars

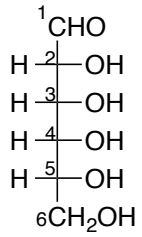

D-Allose

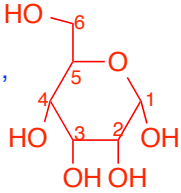

Bonds in Haworth projections are up/down only, no axial or equatorial, no wedge/dash

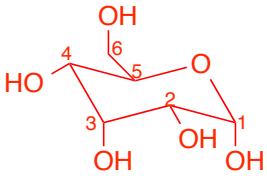

C1-C4 are "down" but alternate axial-equatorial. Take special note of the angles of the equatorial groups - parallel to bonds in the ring.

C1 OH (anomeric) points "down" for alpha (α)

α-D-Allopyranose

(b)

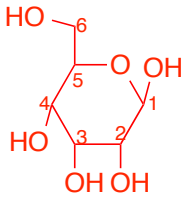

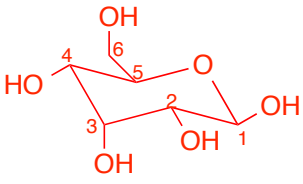

Everything except C1 is the same as part (a)

β-D-Allopyranose

(c)

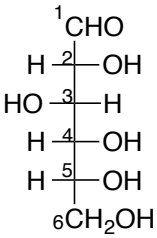

D-Glucose

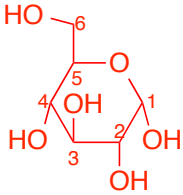

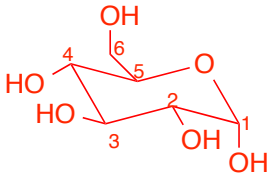

Everything except C3 is the same as part (a)

α-D-Glucopyranose

(d)

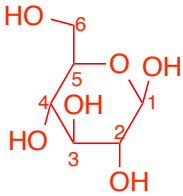

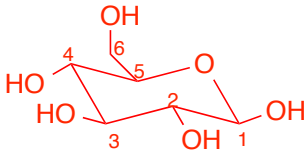

Hey, look at that! They're all equatorial! Notice that equatorial bond angles still point up or down, not horizontally

Everything except C1 is the same as part (c)

β-D-Glucopyranose

(e)

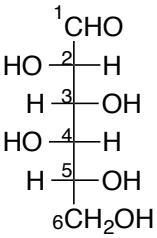

D-Idose

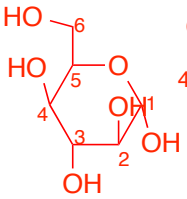

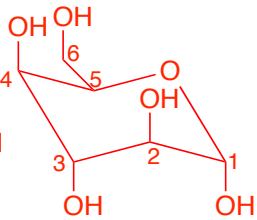

C2 and C4 differ from part (a)

α-D-Idopyranose

(f)

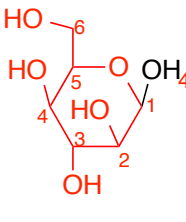

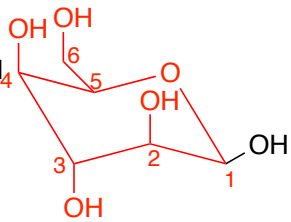

Everything except C1 is the same as part (e)

α-D-Idopyranose