Chapter 14 HW – Conjugation and Aromaticity – Resonance City!

13. How many **pi electrons** in the *longest conjugated pi system* in each molecule? Write your answer (number) in the box provided.

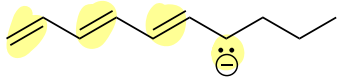

$\boxed{8}$

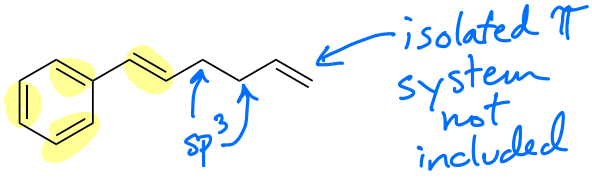

$\boxed{8}$

14.

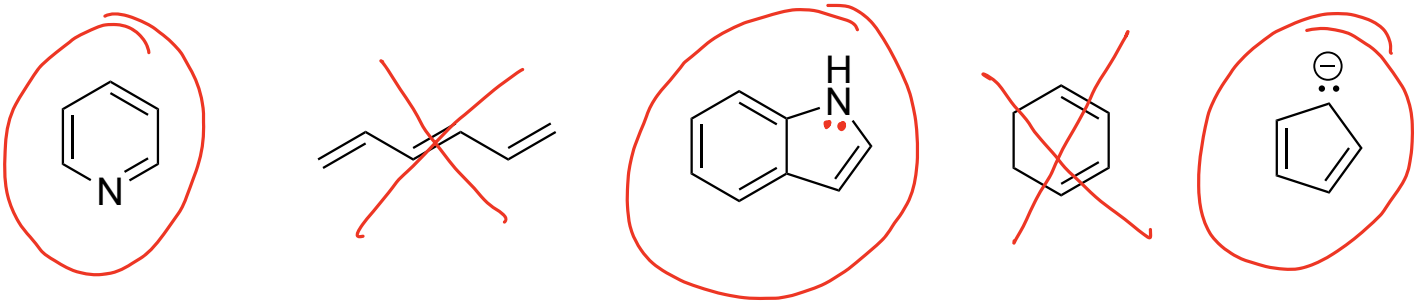

Circle each compound that is aromatic. Draw an X over the compounds that are NOT aromatic.

15. Draw the **major product** in each **elimination** reaction below. Ignore potential substitution products.

(a)

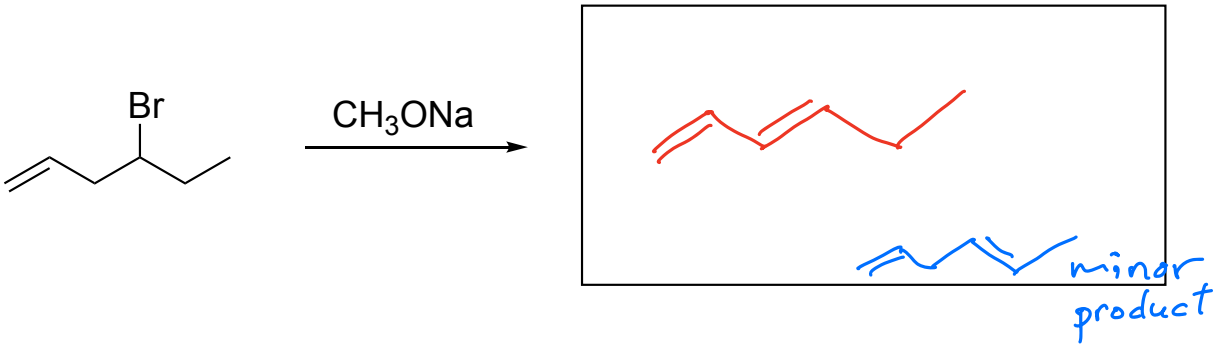

(b)

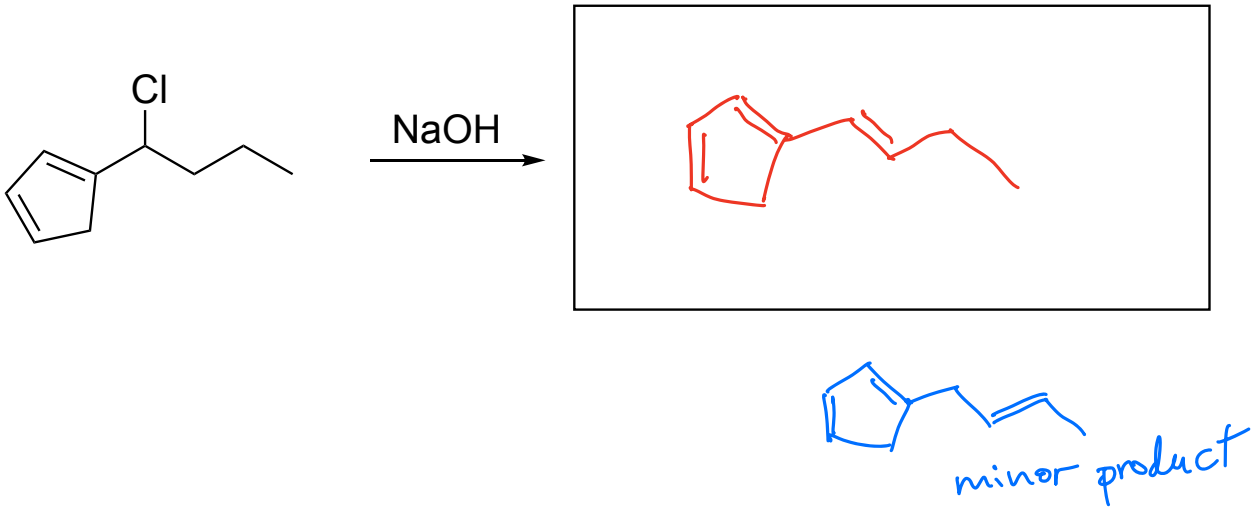